WINTER HOLIDAYS HOMEWORK

(2023-24)

Class-II

Important Note

Winter Vacation commences w.e.f **25.12.2023** (Monday) and school will reopen on **05.01.2024** (Friday).

Homework should be done neatly and in a proper way & it will be considered for Internal Assessment.

Kindly pay the fee (Jan-March, 2024) by **10.01.2024.**

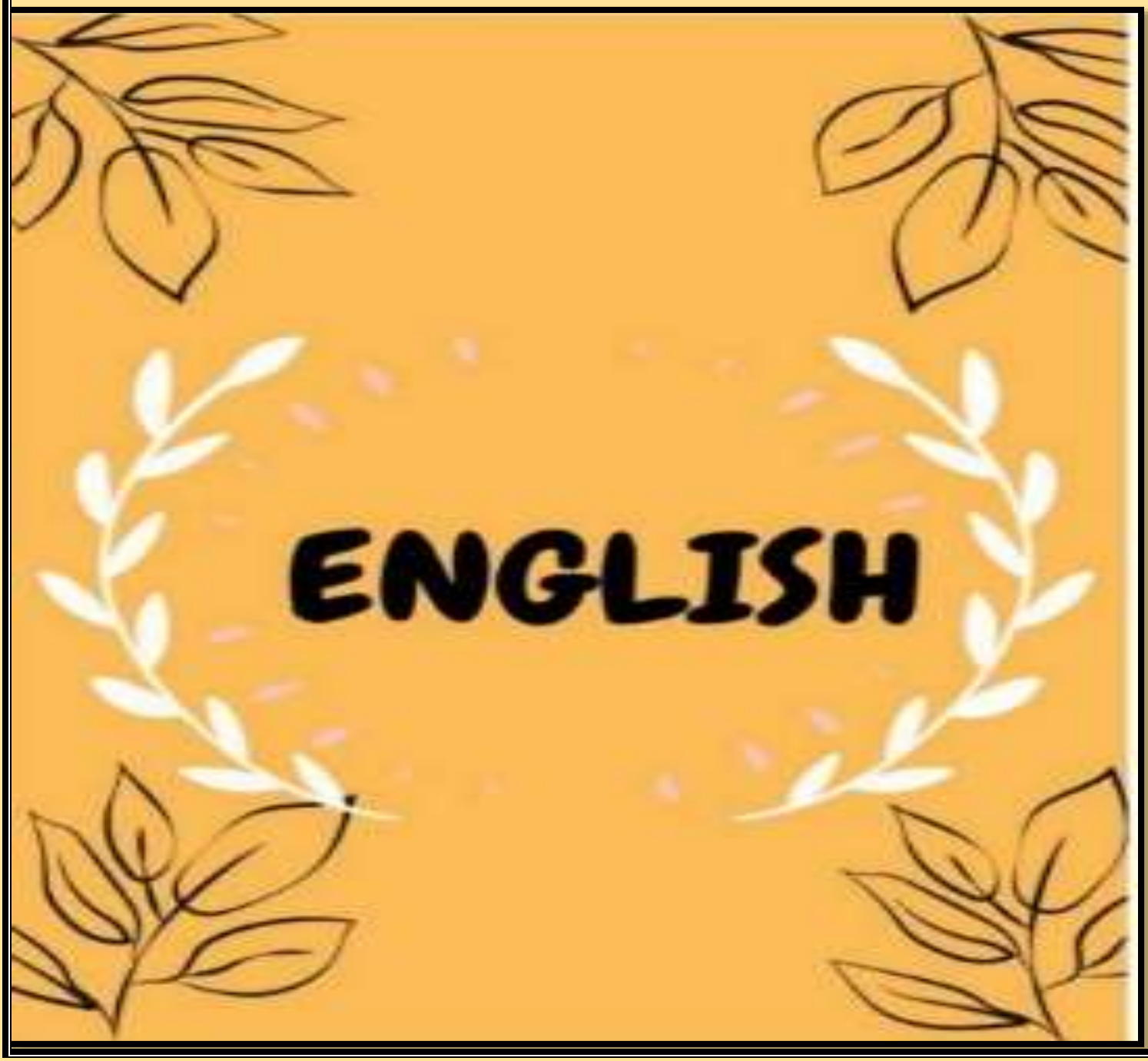

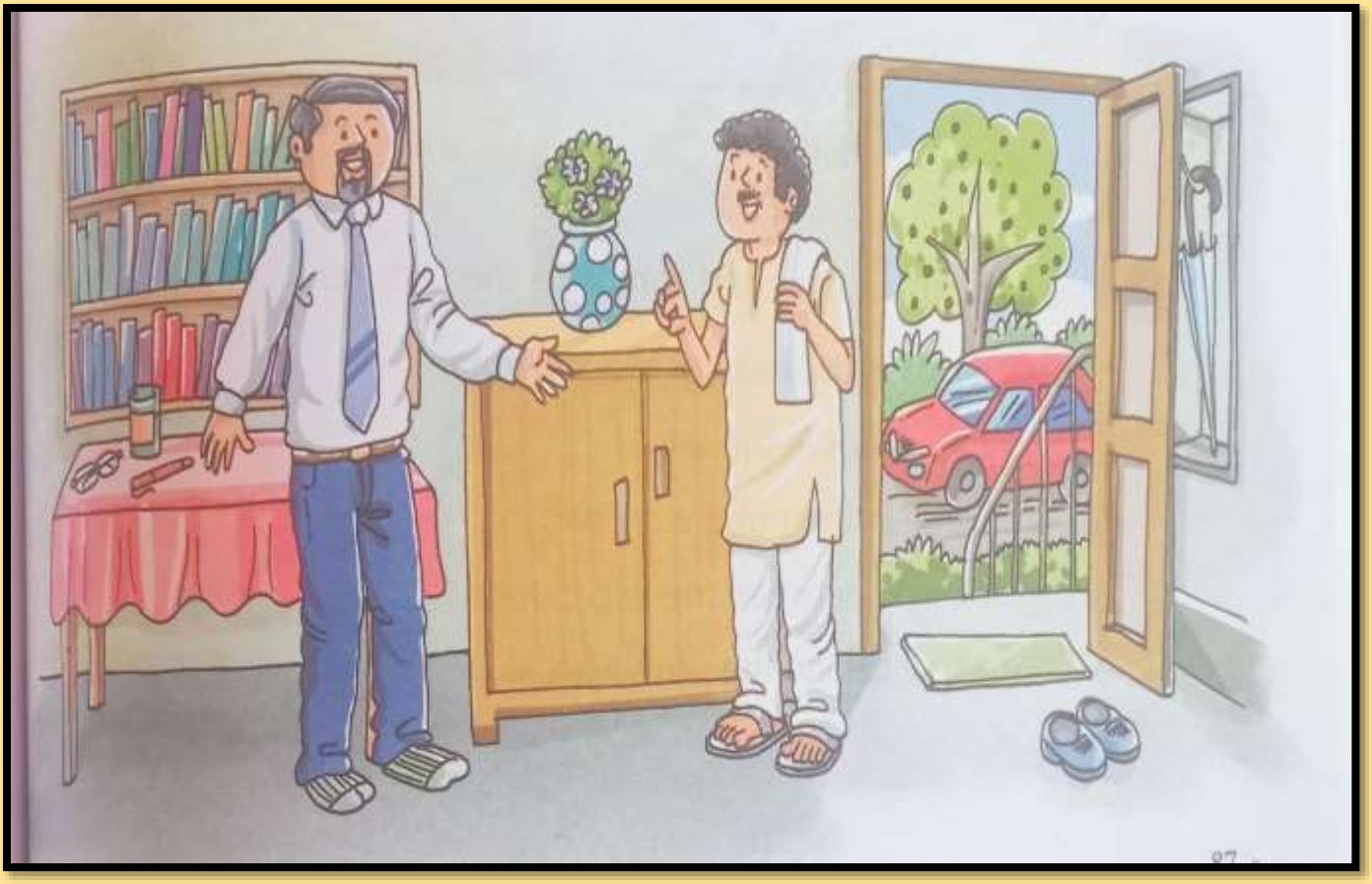

1. Observe the picture carefully and write 8 lines in your English notebook.

2.

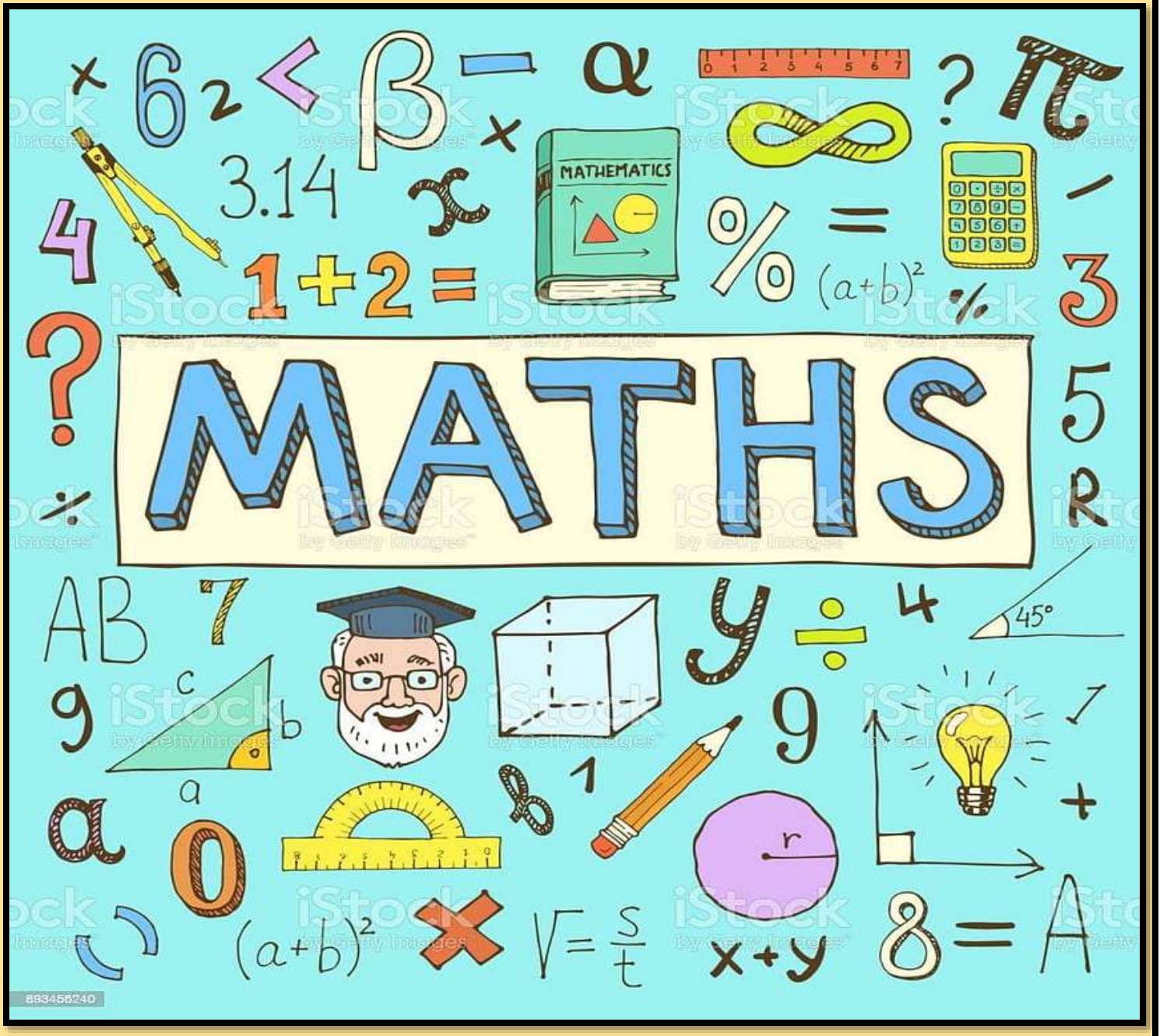

Read the Extended Reading book.

   L-The Thirsty Crow
   L- The Three Billy

Find any five Nouns, Verbs, Adjectives from both the stories and frame meaningful sentences of these words, in your English notebook.

You can take print outs and paste them in Maths Notebook.

Mental Maths

Read the story. Draw hands on the clock to show the time it happened.

1. The show opens at 10 o' clock.
2. After 1 hour, the clown came.
3. After half an hour, the ring master came with lions.
4. After half an hour, magic tricks were shown.
5. After 1 hour, the show ended.

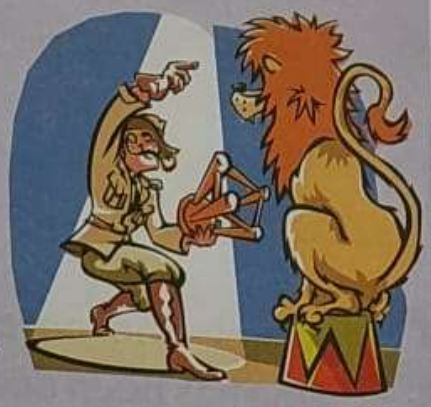

(a)

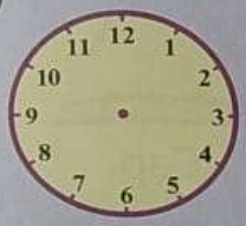

Show opens

(b)

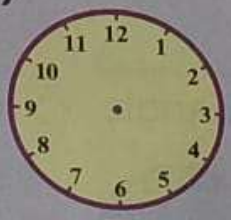

Clown came after 1 hour

(c)

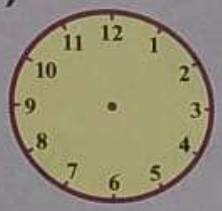

Lions (after half an hour)

(d)

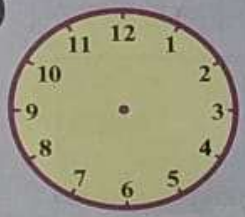

Magic tricks (after half an hour)

(e)

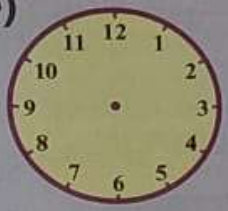

Show Ends

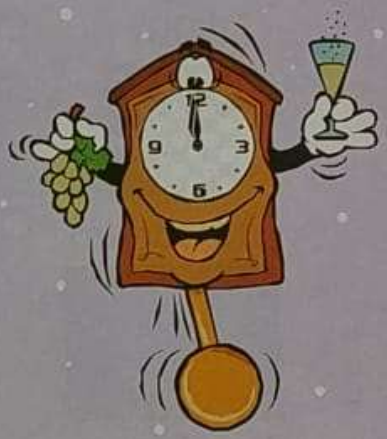

(i) At what time, did the show end ? _____

(ii) What was the total duration of the show ? _____

(iii) If the next show will start after 2 hours, at what time will it start ? _____

1.

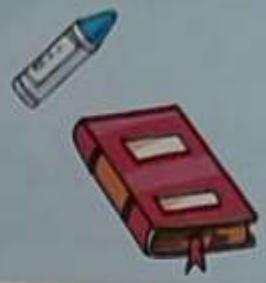

Use the scale to measure the lengths of the following objects.

a) My tiffin box is _____ cm long.

b) My neighbour's crayon is _____ cm long.

c) The duster in the class is _____ cm long.

d) My friend's notebook is _____ cm long.

2. Can you think of four objects we could measure in metres?

a) _____ b) _____

c) _____ d) _____

3. Can you think of four objects we could measure in centimetres?

a) _____ b) _____

c) _____ d) _____

4. Convert into metres.

a) 300 cm = _____ m b) 500 cm = _____ m

c) 900 cm = _____ m d) 100 cm = _____ m

e) 400 cm = _____ m f) 700 cm = _____ m

5.

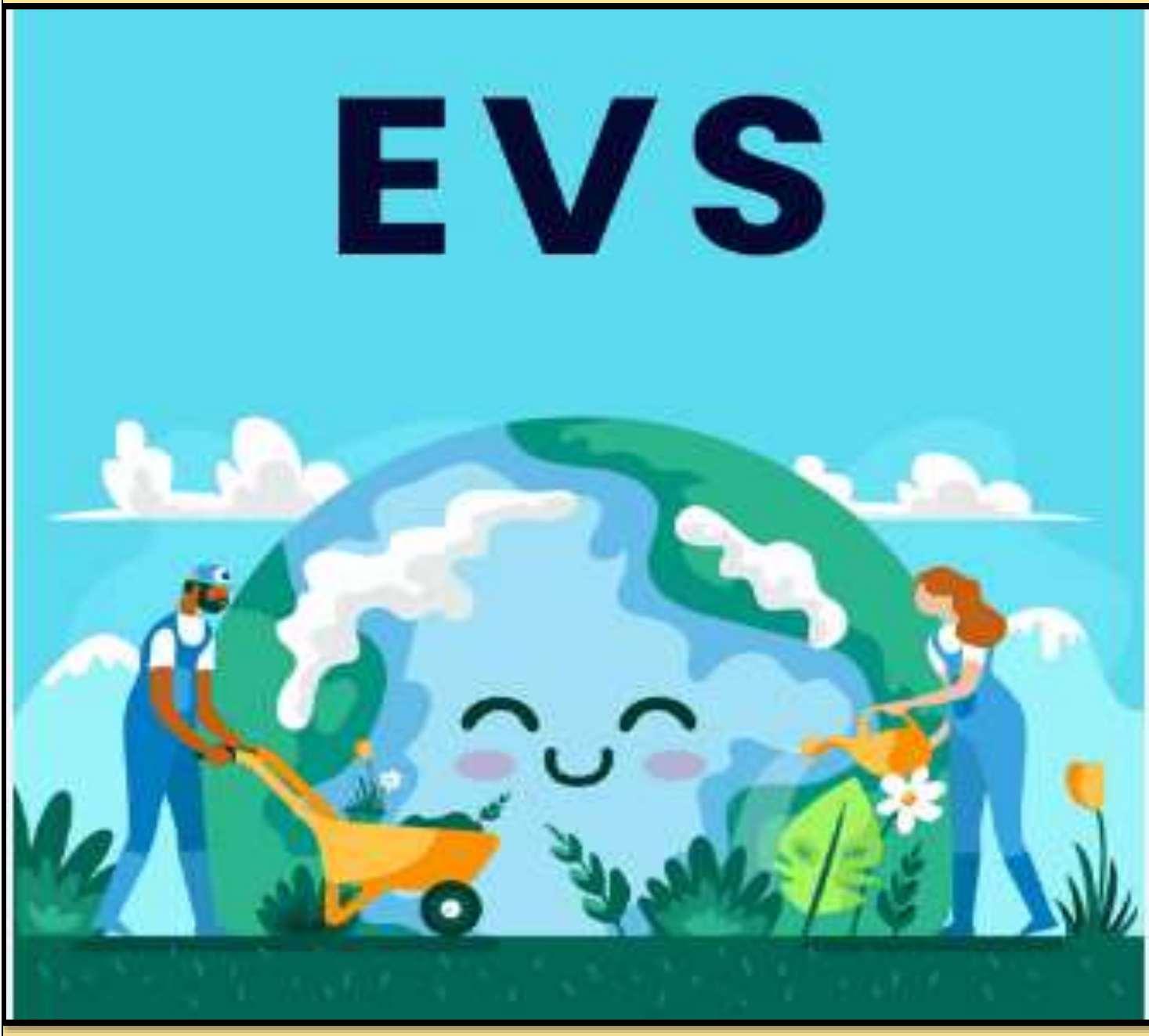

Convert into centimetres.

a) 6 m = _____ cm b) 8 m = _____ cm

c) 1 m = _____ cm d) 2 m = _____ cm

e) 7 m = _____ cm f) 3 m = _____ cm

Take print out or do it in EVS note book.

Make a diary with the blank pages of your old notebook. Write birthdays, anniversaries and other important days of your family members in it.

Here are the steps to send a letter, but in a jumbled order. Number the sentences to get the correct order:

_____ Write the address of the person you are sending the letter/card to on the envelope.

_____ The postman will collect and deliver the letter.

_____ Put a stamp on the right hand top corner.

_____ Put it in an envelope and seal it.

_____ Walk to the nearest post box and post it.

_____ Don't forget the pin code.

_____ Write a letter or a card.

Explore

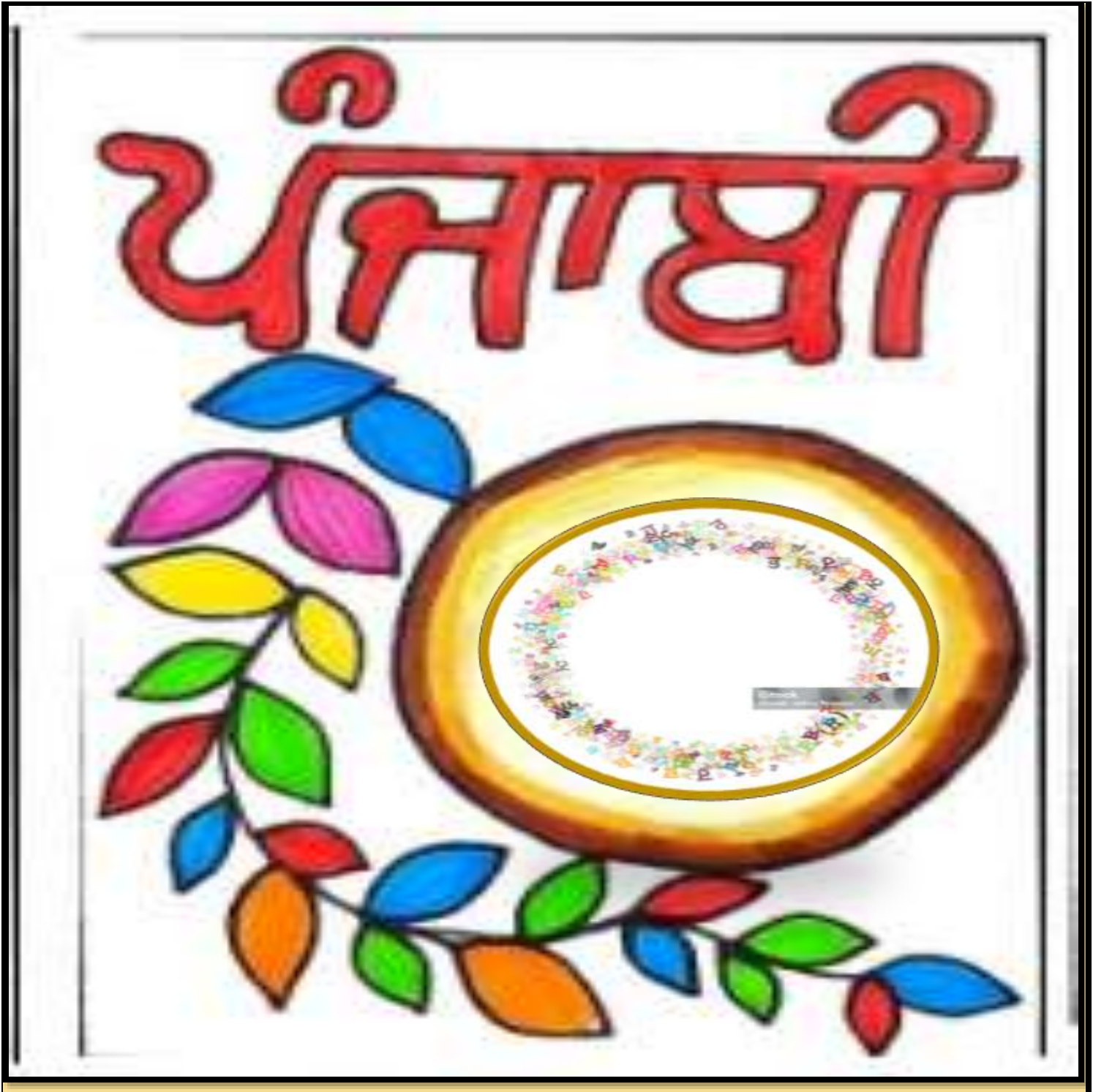

Do you enjoy all seasons where you live? In which months do they come? Write down the names of the months against each season.

1. Summer: _____

2. Monsoon: _____

3. Autumn: _____

4. Winter: _____

5. Spring: _____

Do page no. 86, 87, 88, 89, 92 in book.